AMONG US

Nombramos los polígonos

		¿Cuántos lados tiene?	¿Cómo se llama?
1	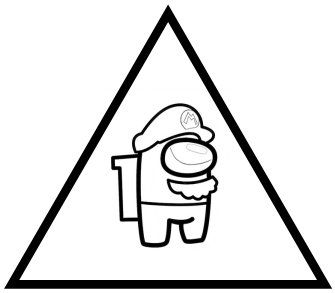		
2	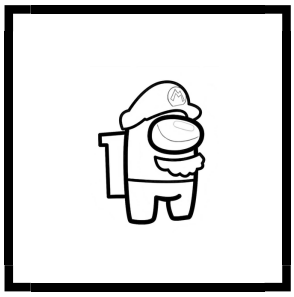		
3	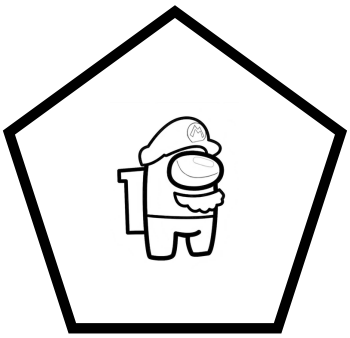		
4	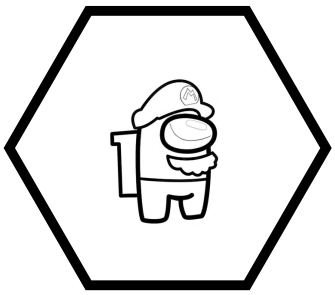		
5	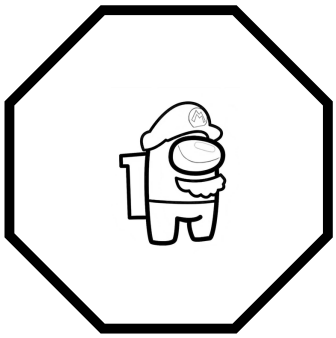		